Addition

2 + 1 = ☐	4 + 2 = ☐
3 + 2 = ☐	6 + 5 = ☐
5 + 1 = ☐	3 + 4 = ☐
2 + 8 = ☐	2 + 0 = ☐
7 + 1 = ☐	4 + 1 = ☐
6 + 1 = ☐	8 + 1 = ☐
2 + 6 = ☐	3 + 1 = ☐
5 + 2 = ☐	5 + 3 = ☐

Addition

4 + 1 = ☐	3 + 2 = ☐
0 + 2 = ☐	5 + 5 = ☐
3 + 1 = ☐	3 + 4 = ☐
1 + 8 = ☐	2 + 0 = ☐
2 + 1 = ☐	4 + 4 = ☐
1 + 1 = ☐	8 + 2 = ☐
2 + 6 = ☐	3 + 1 = ☐
2 + 2 = ☐	5 + 3 = ☐

Count the fruits ,write the numbers. find the sum

8 + 1 = ☐

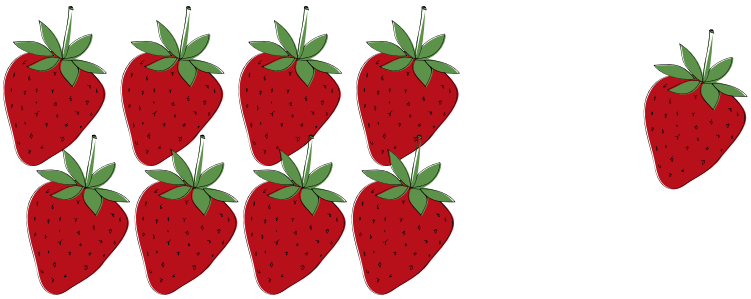

5 + 1 = ☐

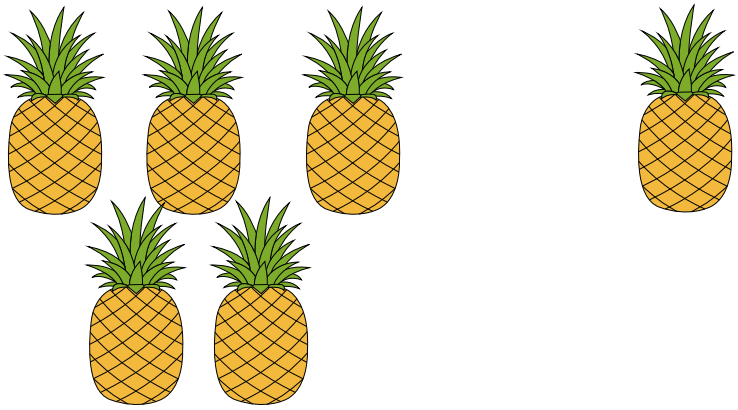

3 + 1 = ☐

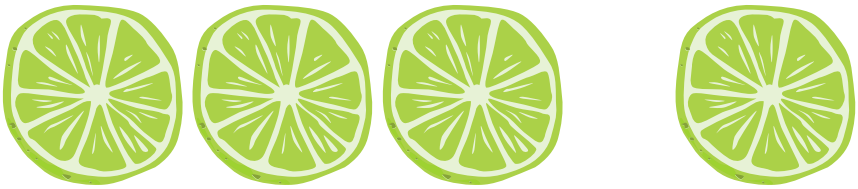

Count the fruits ,write the numbers. find the sum

1 + 1 = ☐

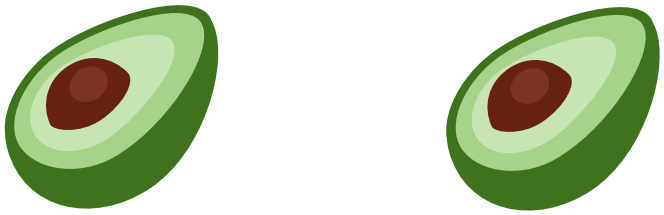

6 + 1 = ☐

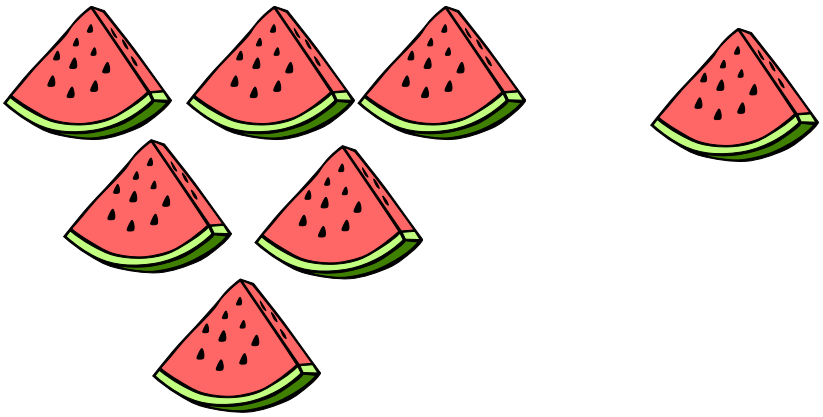

4 + 1 = ☐

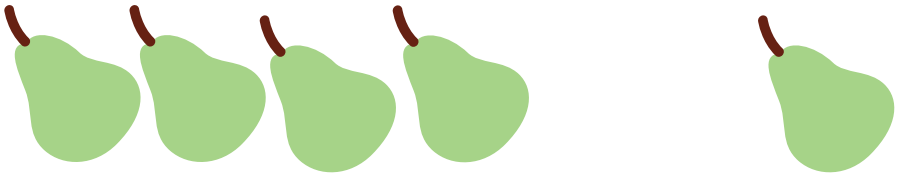

Count the fruits ,write the numbers. find the sum

7 + 1 = ☐

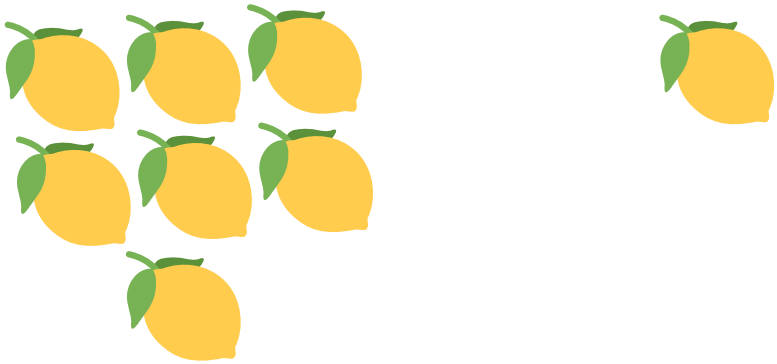

5 + 2 = ☐

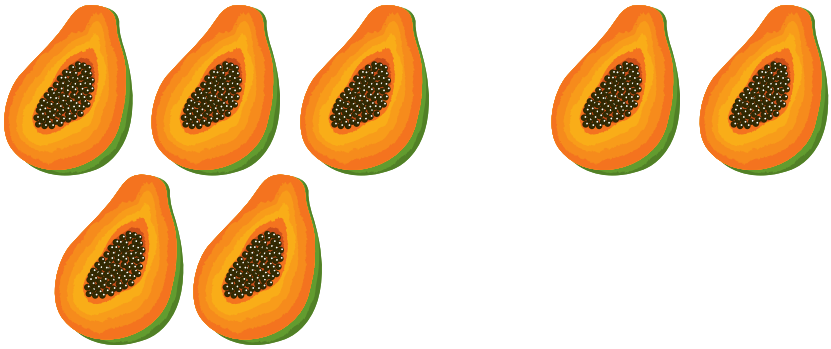

2 + 2 = ☐

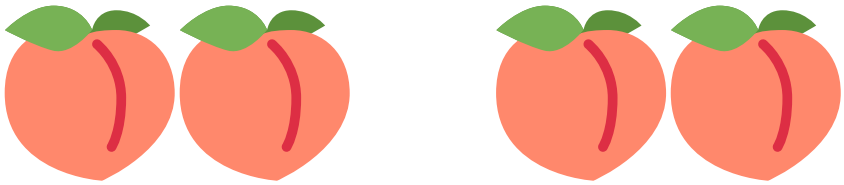

Count and Write

Count the circles, Write the numbers. Find the sum.

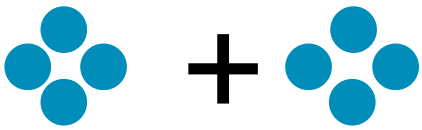

4 + 4 = 8

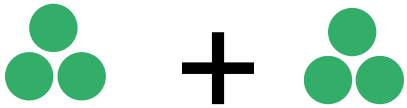

___ + ___ =

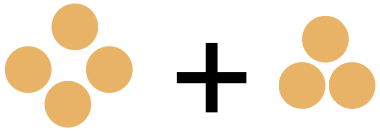

___ + ___ =

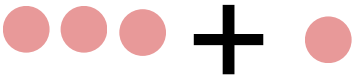

___ + ___ =

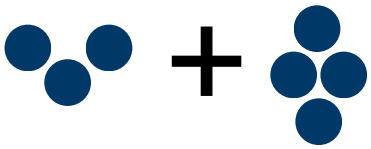

___ + ___ =

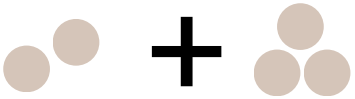

___ + ___ =

Count and Write

Count the circles, Write the numbers. Find the sum.

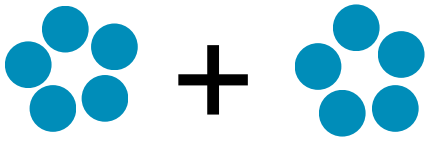

+ ____ + ____ = ☐

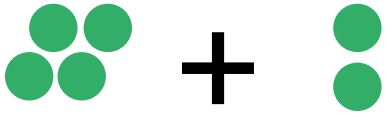

+ ____ + ____ = ☐

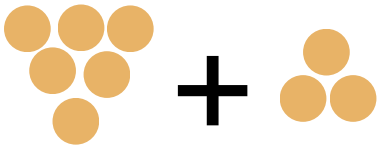

+ ____ + ____ = ☐

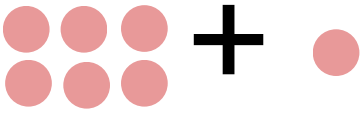

+ ____ + ____ = ☐

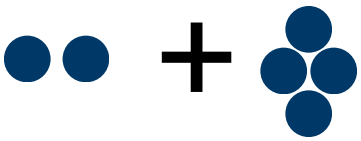

+ ____ + ____ = ☐

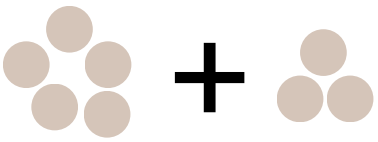

+ ____ + ____ = ☐

Count and Write

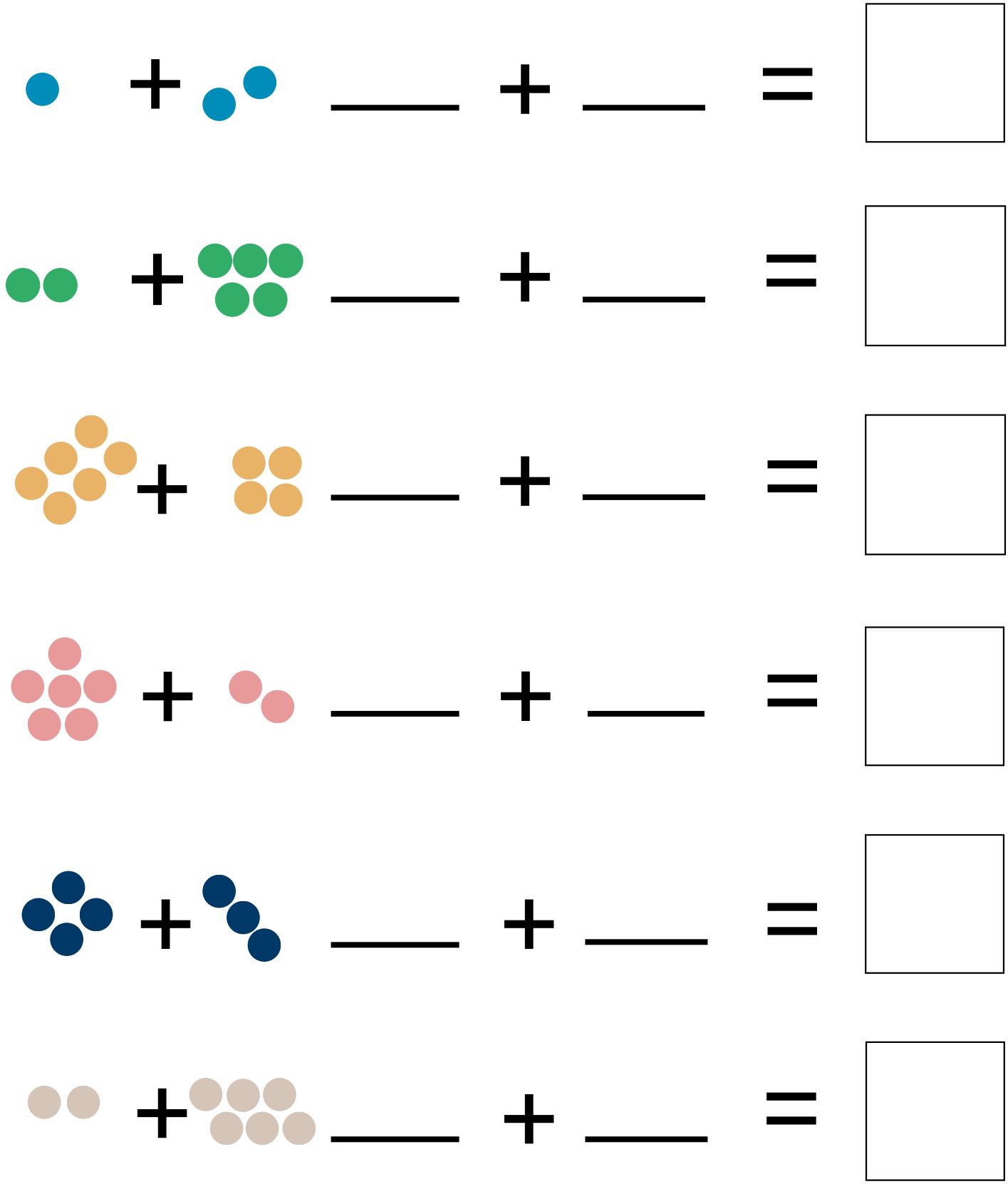

Count the circles, Write the numbers. Find the sum.

Count and Write

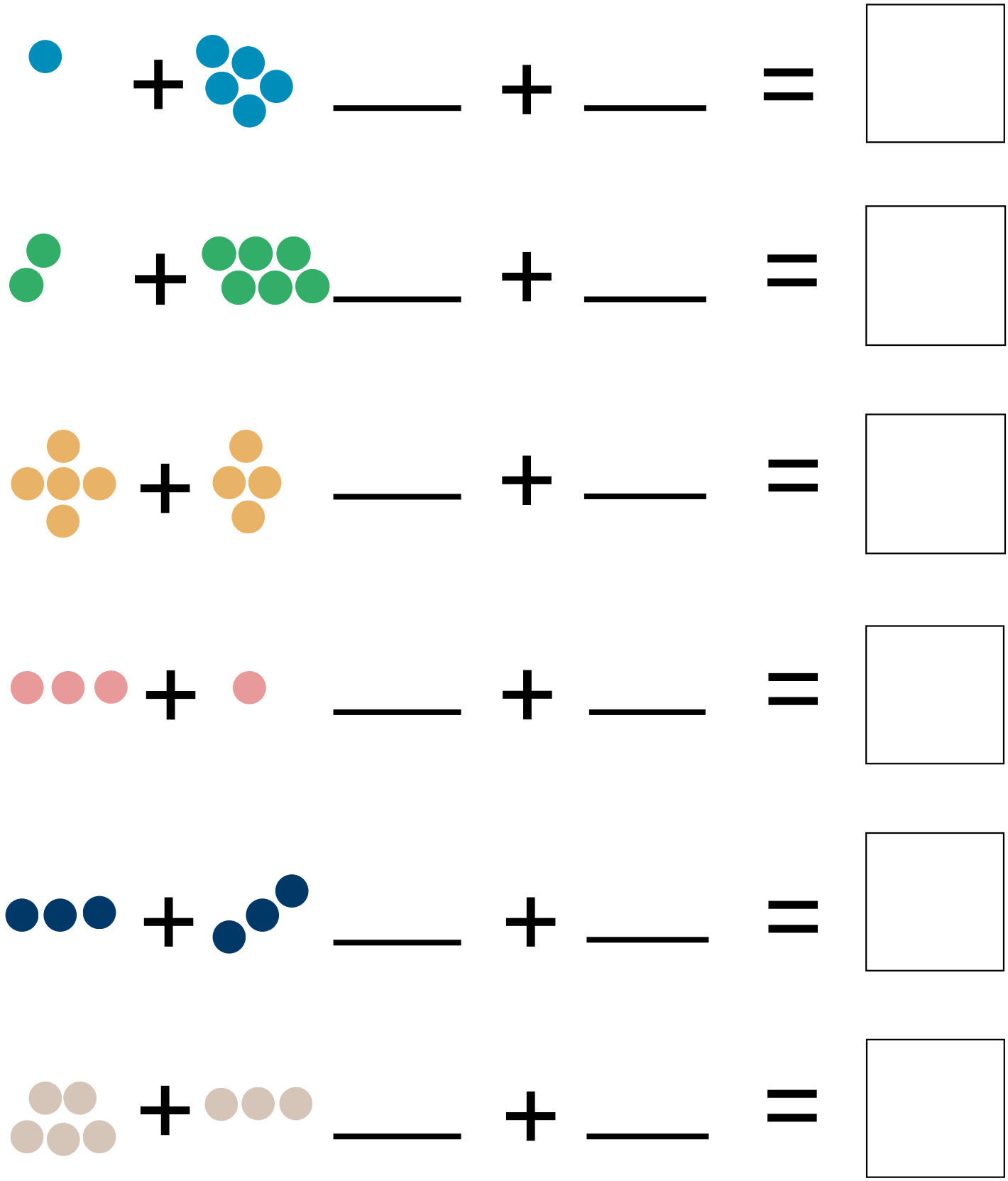

Count the circles, Write the numbers. Find the sum.

Count and Write

Count the circles, Write the numbers. Find the sum.

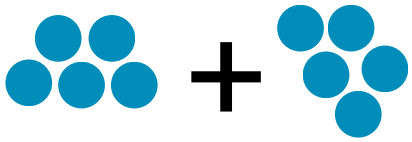

\+ ____ + ____ = ☐

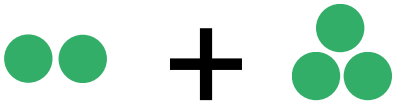

\+ ____ + ____ = ☐

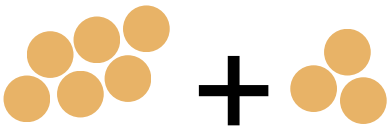

\+ ____ + ____ = ☐

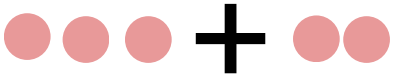

\+ ____ + ____ = ☐

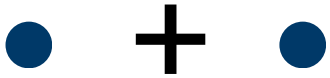

\+ ____ + ____ = ☐

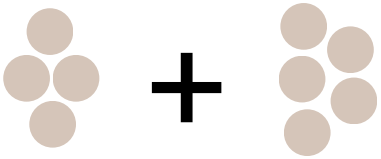

\+ ____ + ____ = ☐